Math Concept Reader

Numbers at the Lake

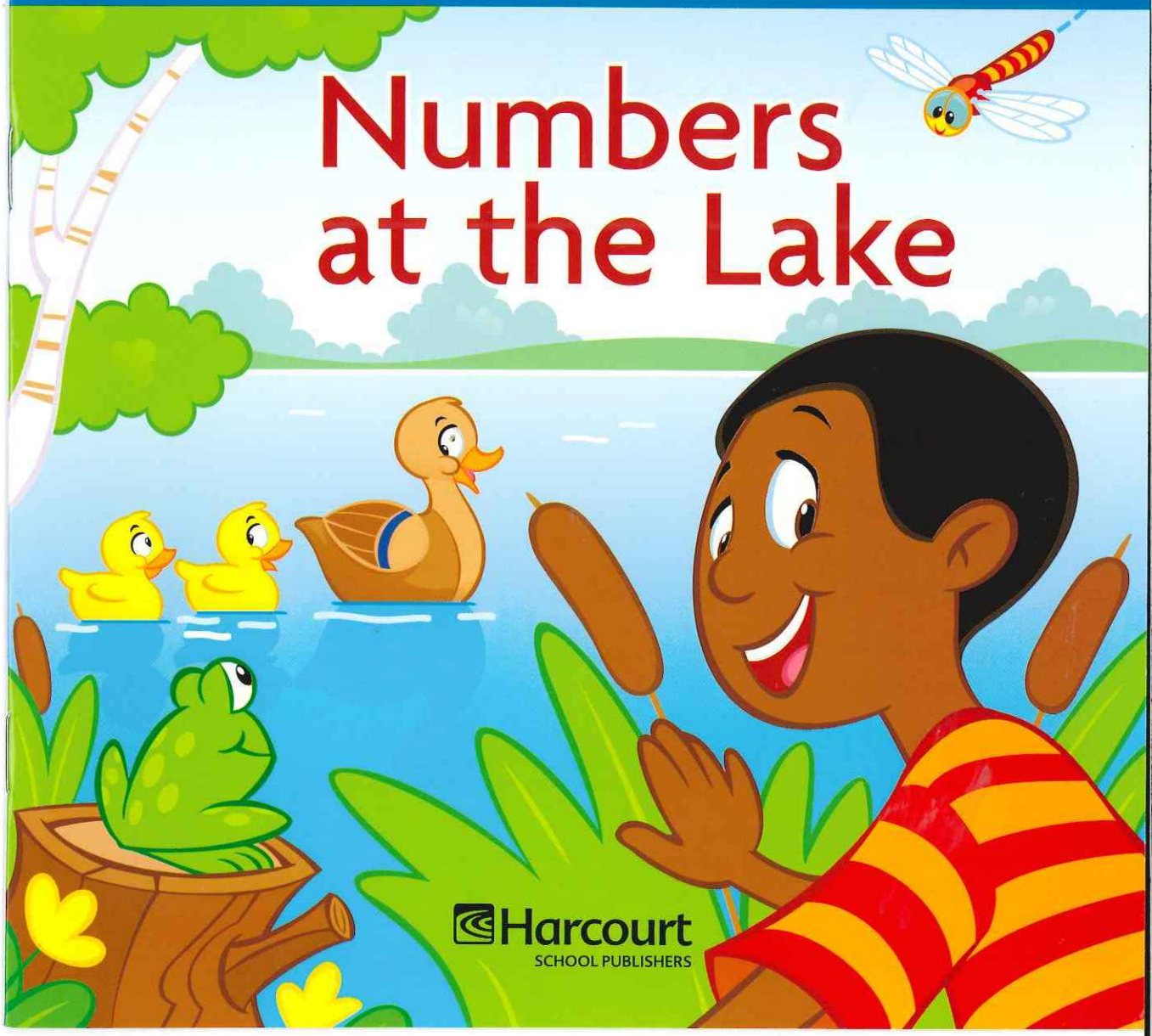

Harcourt
SCHOOL PUBLISHERS

Math Concept Reader

Numbers at the Lake

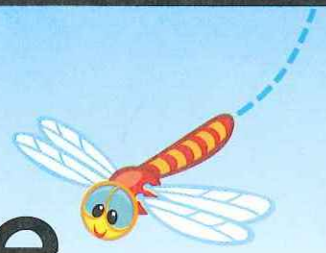

by Amy Ayers
Illustrations by Lorin Walter

Copyright © Gareth Stevens, Inc. All rights reserved.

Developed for Harcourt, Inc., by Gareth Stevens, Inc. This edition published by Harcourt, Inc., by agreement with Gareth Stevens, Inc. No part of this publication may be reproduced or transmitted in any form or by any means, electronic or mechanical, including photocopy, recording, or any information storage and retrieval system, without permission in writing from the copyright holder.

Requests for permission to make copies of any part of the work should be addressed to Permissions Department, Gareth Stevens, Inc., 330 West Olive Street, Suite 100, Milwaukee, Wisconsin 53212. Fax: 414-332-3567.

HARCOURT and the Harcourt Logo are trademarks of Harcourt, Inc., registered in the United States of America and/or other jurisdictions.

Printed in China

ISBN 13: 978-0-15-360217-7
ISBN 10: 0-15-360217-1

6 7 8 9 10 0940 16 15 14 13 12 11 10 09

Harcourt
SCHOOL PUBLISHERS

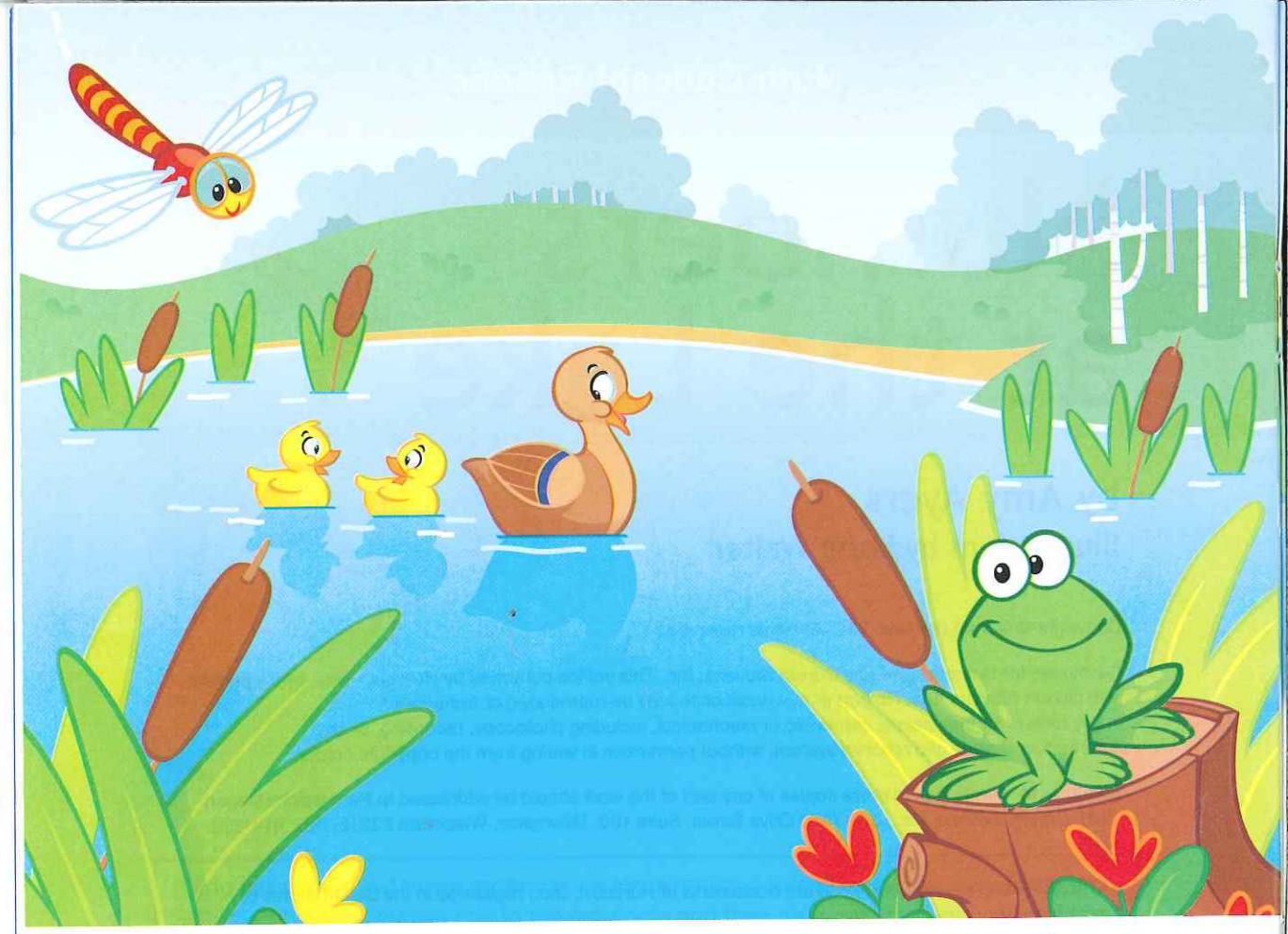

I am at the lake.

It is sunny.

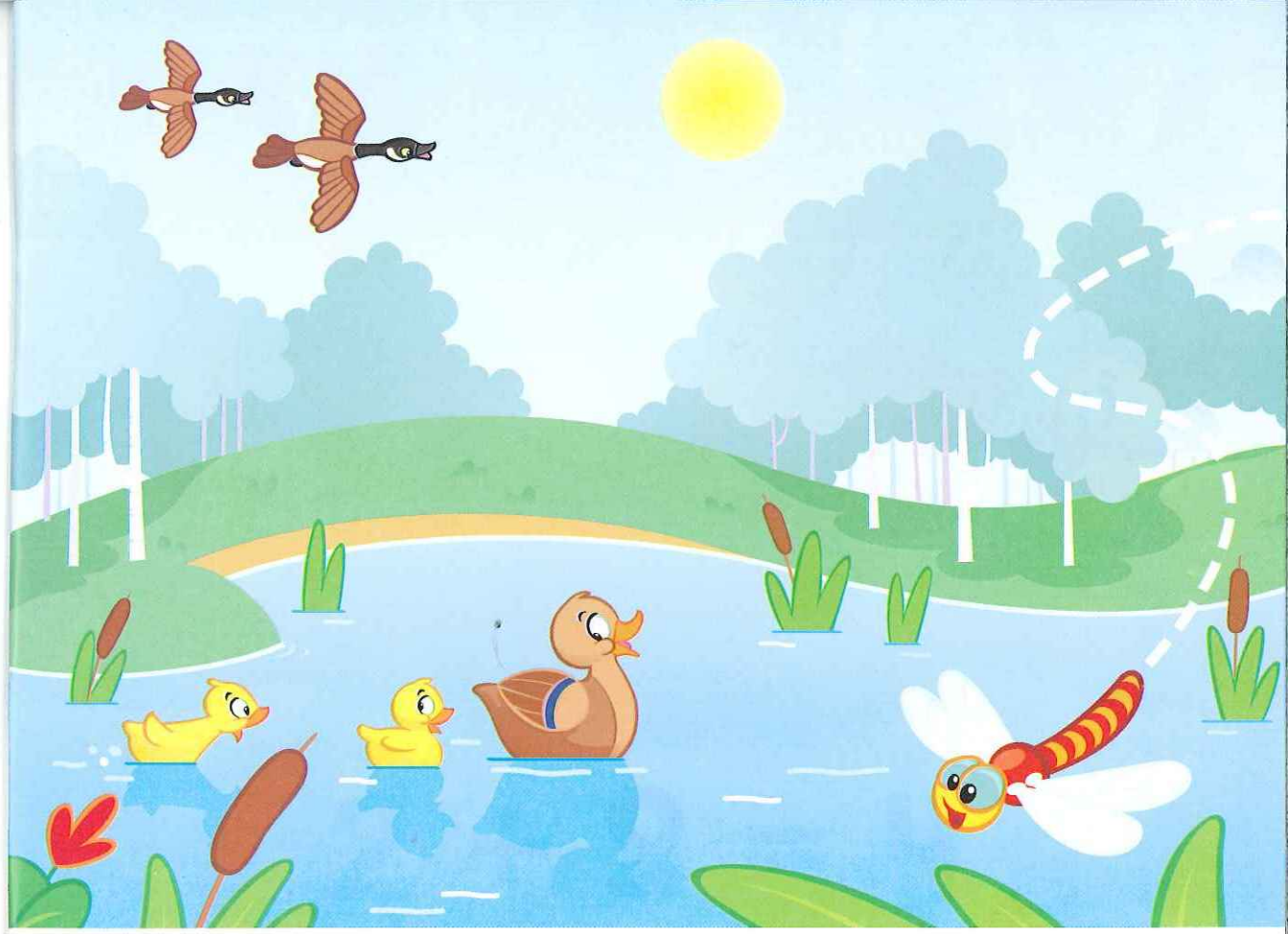

I see animals.
They are in and near the lake.

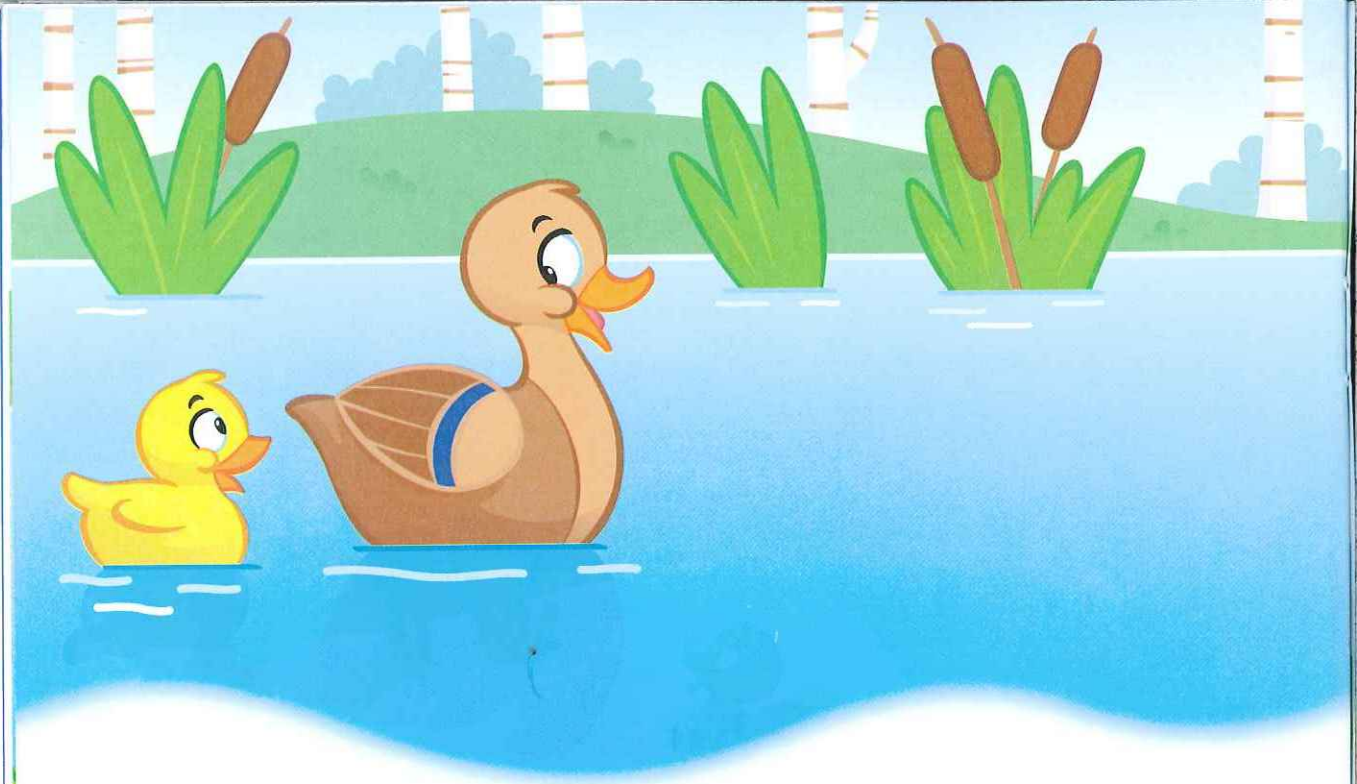

2

I see 2 ducks.
They swim in the water.

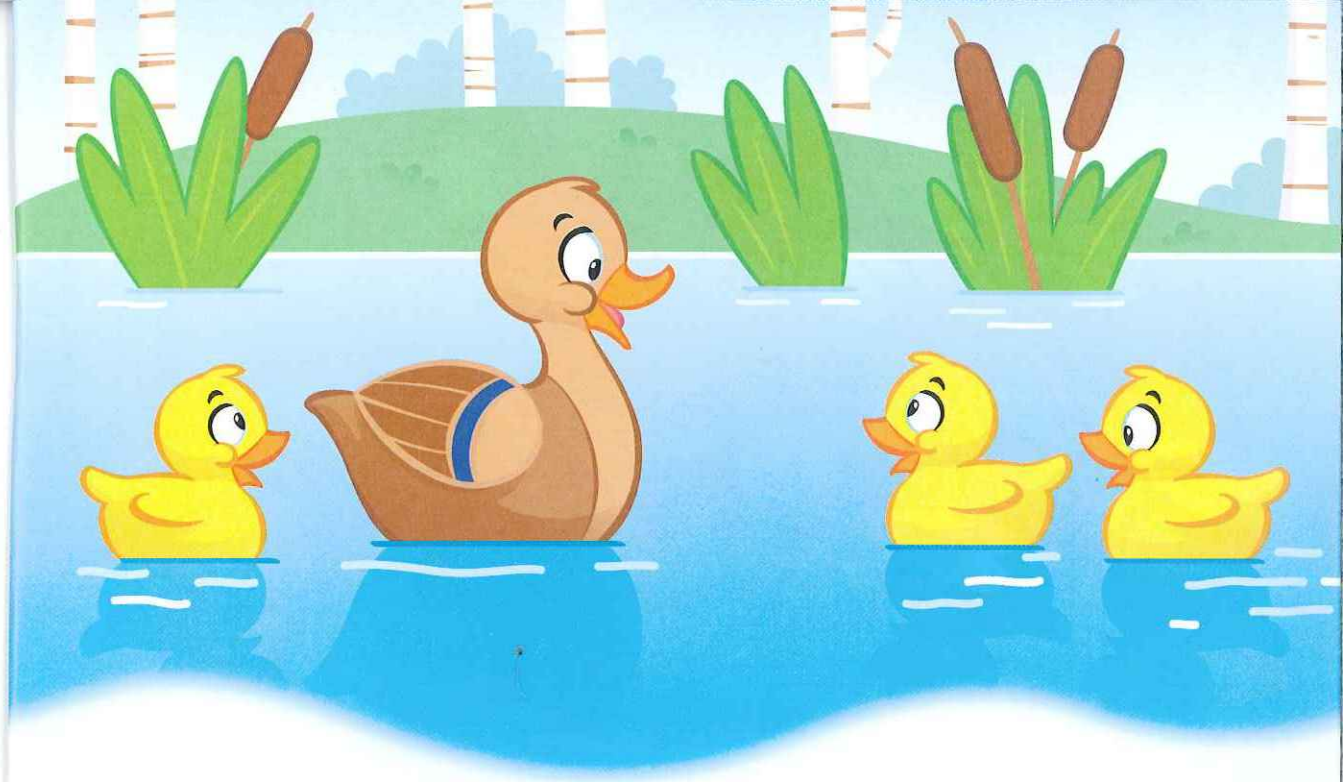

2 + 2 = 4

I see 2 more ducks.

There are 4 ducks now.

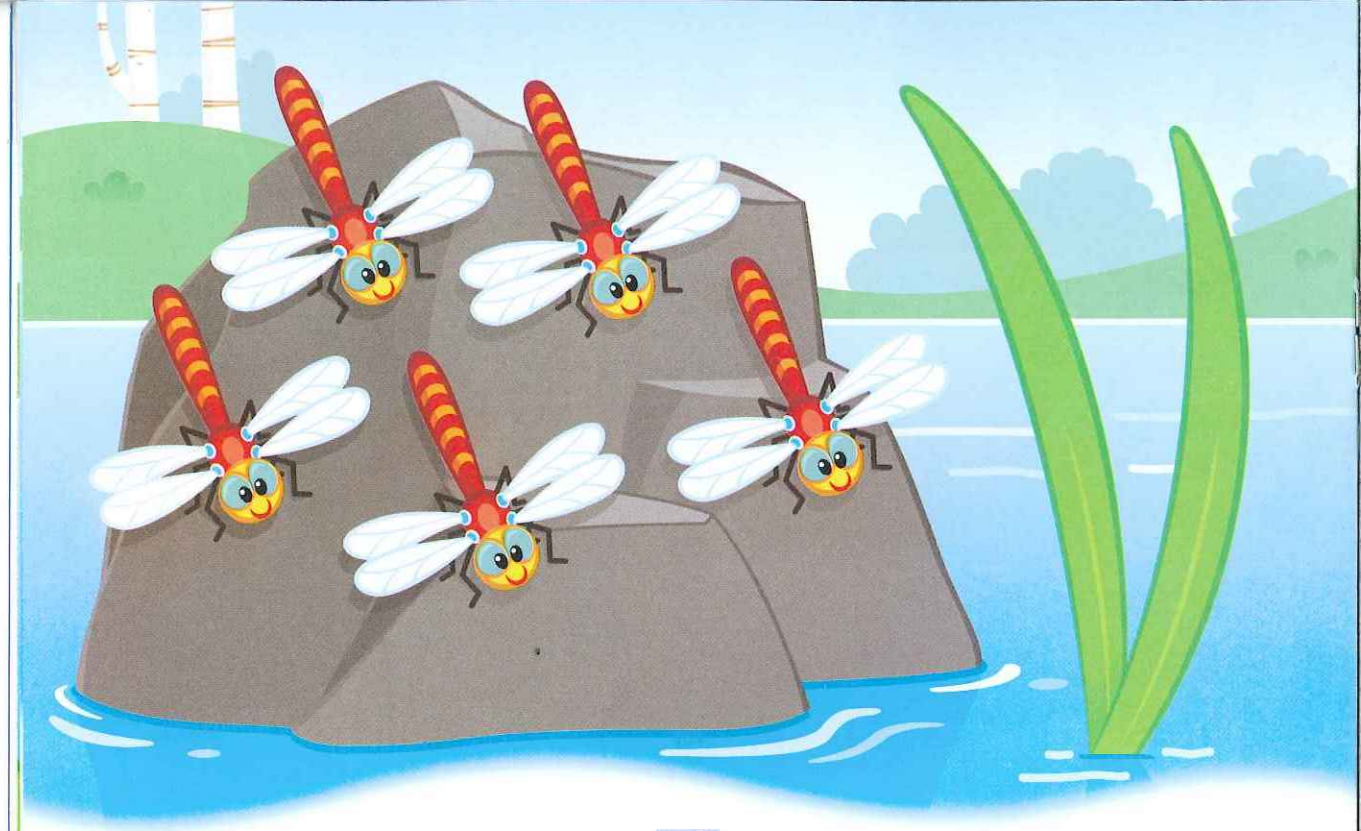

5

I see 5 bugs on a rock.

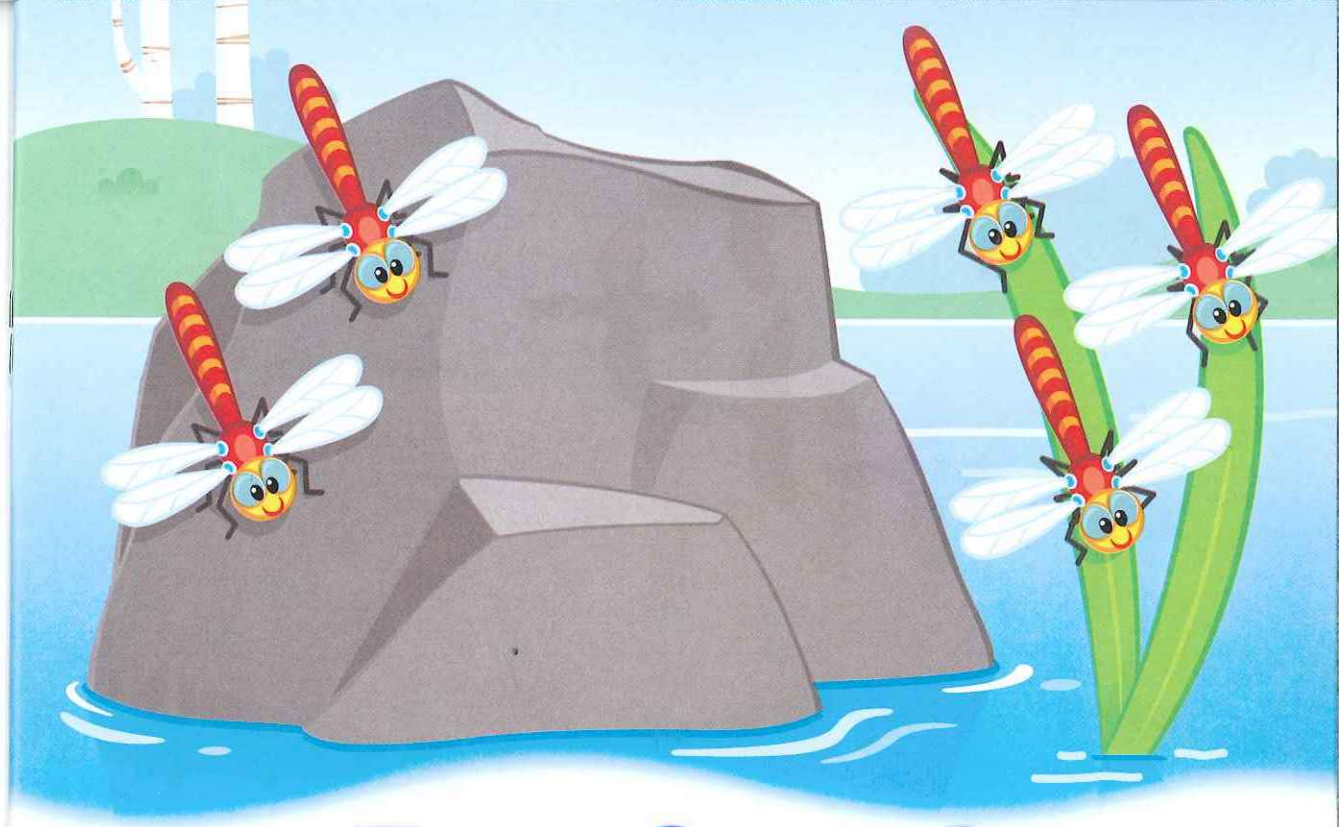

5 − 3 = 2

I see 3 bugs go.

Now 2 bugs are left on the rock.

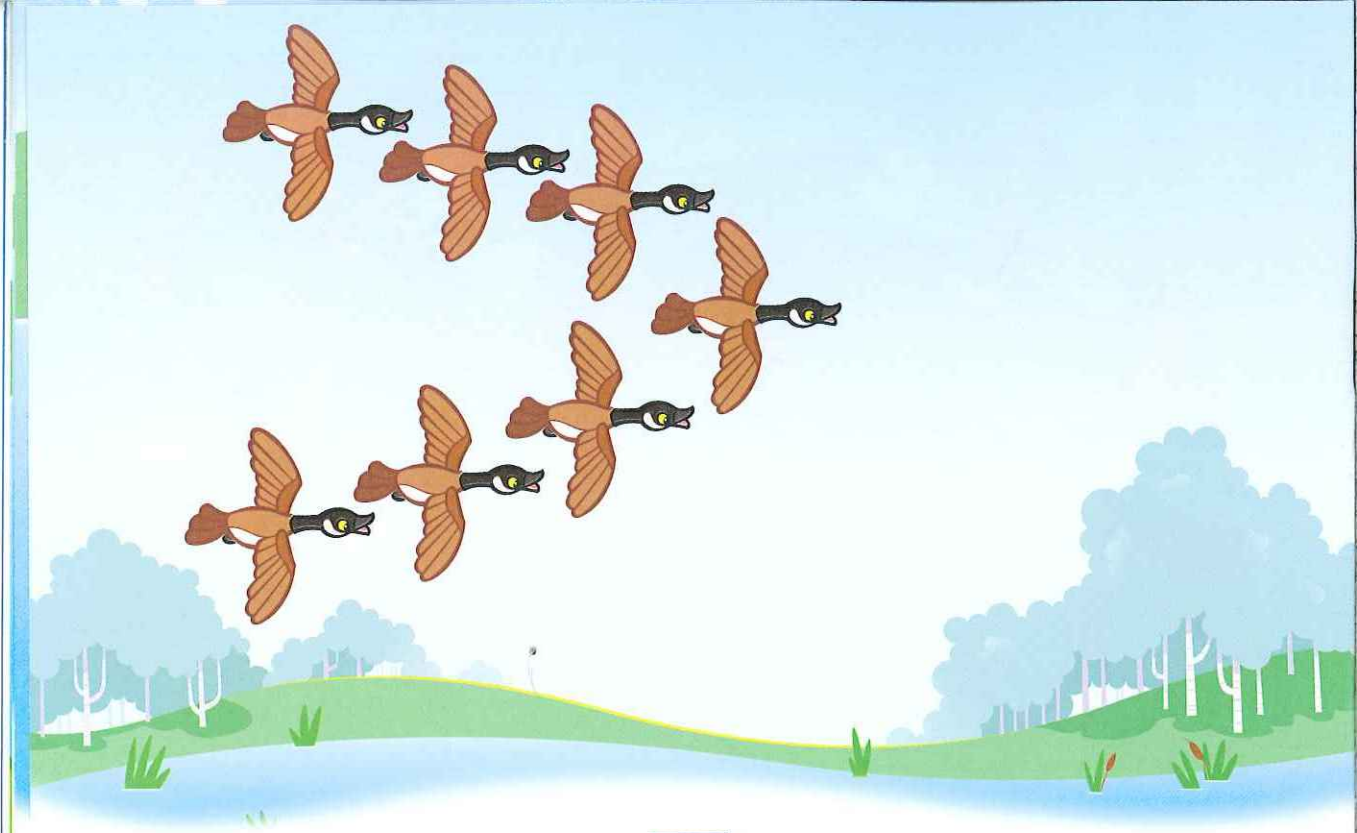

7

I see 7 birds fly in the sky.

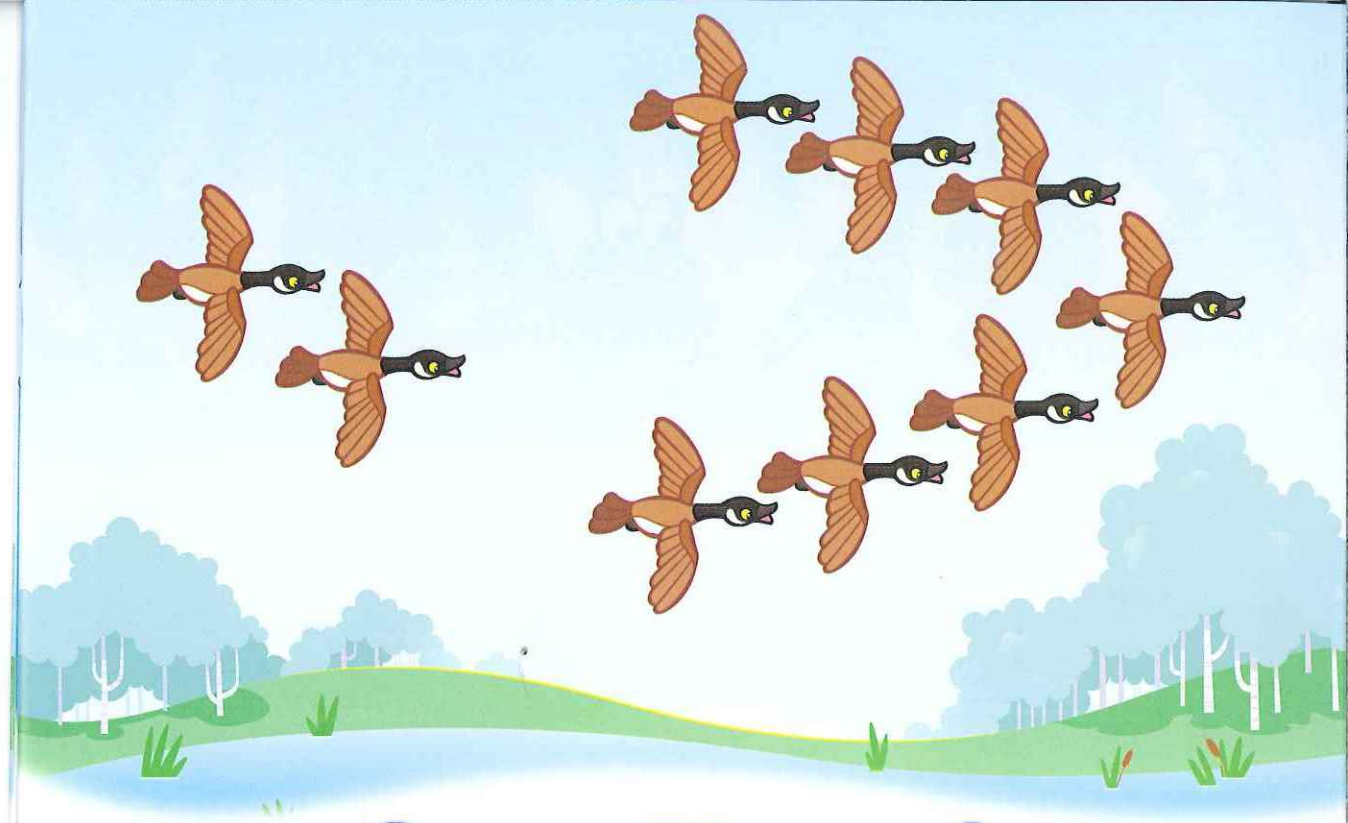

$$2 + 7 = 9$$

I see 2 more birds.
Now 9 birds are in the sky.

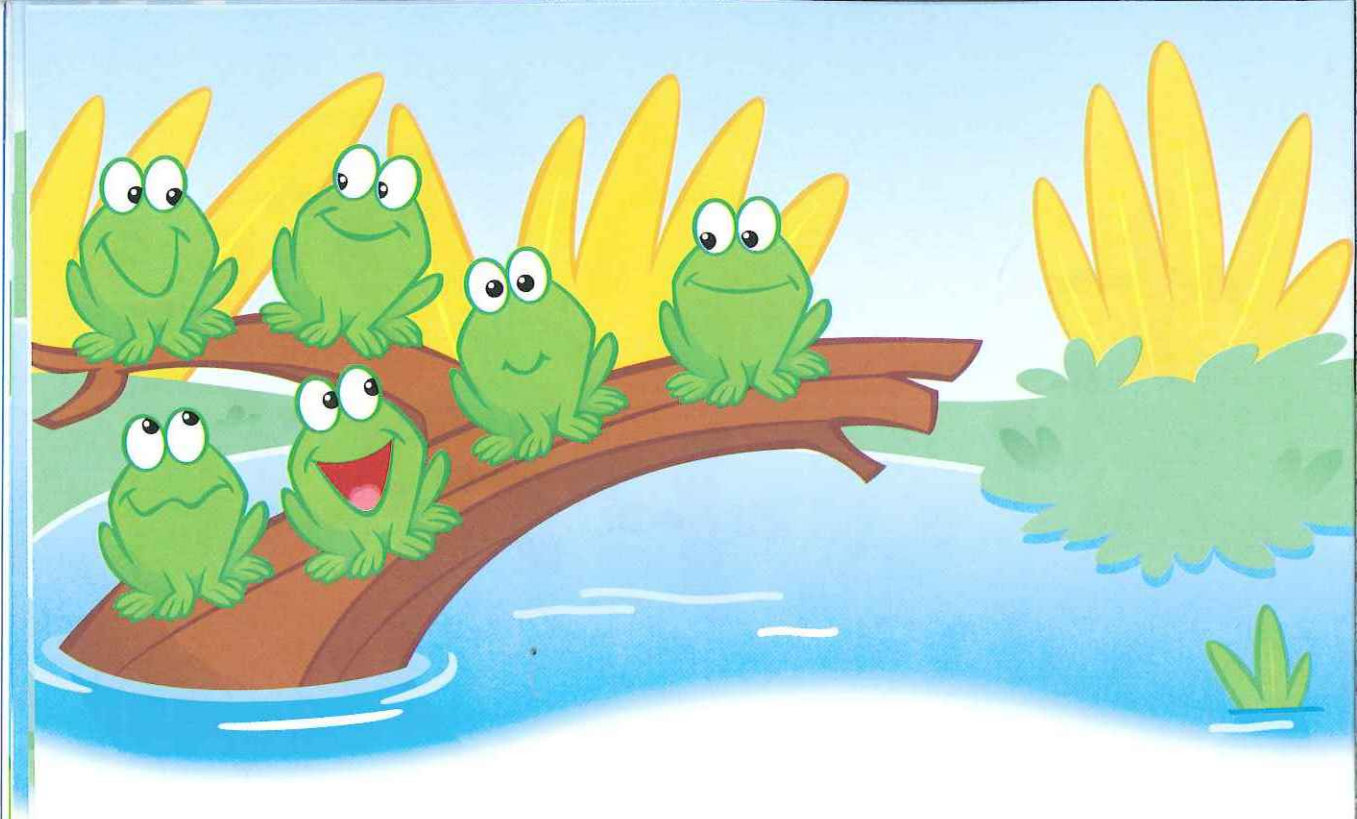

6

I see 6 frogs on a log.

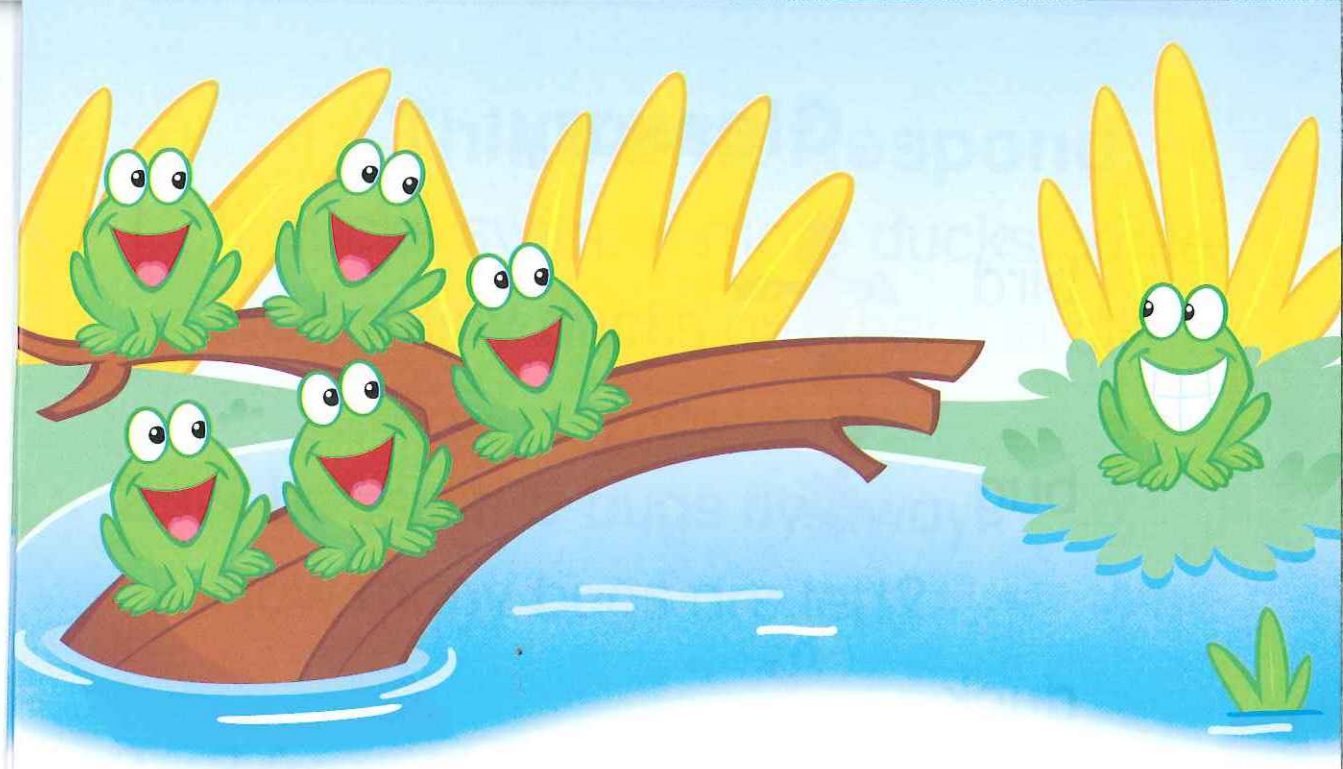

6 − 1 = 5

1 frog goes. Now 5 frogs sit on the log.
I like the lake!

Glossary

bird 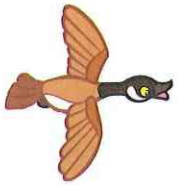

bug 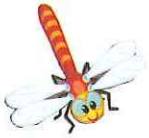

duck 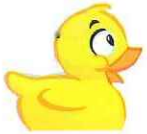

frog 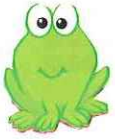

lake 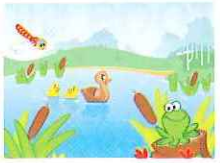

Think and Respond

1. 4 ducks swim. 4 more ducks come.
   How many ducks are there in all?

2. 9 bugs sit. 5 bugs fly away.
   How many bugs are left?

3. 3 frogs hop. 2 more frogs hop.
   How many frogs hop?

WRITE Math

4. Write and draw a number story
   about birds at a lake.